Kitronik

TEACHING RESOURCES

SCHEMES OF WORK
DEVELOPING A SPECIFICATION
COMPONENT FACTSHEETS
HOW TO SOLDER GUIDE

MEASURE THE REMAINING CAPACITY OF AA BATTERIES WITH THIS

BATTERY TESTER KIT

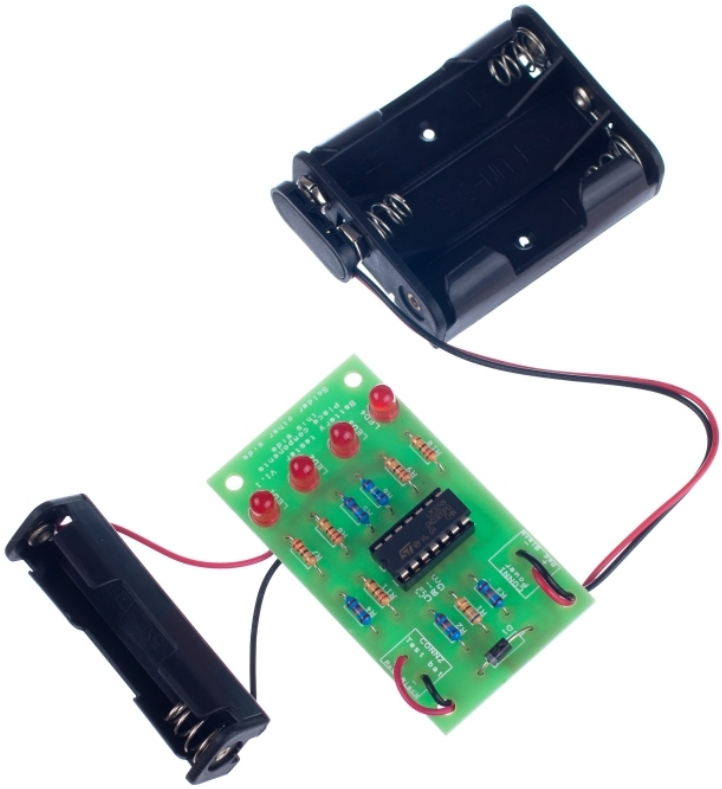

Version 2.0

Index of Sheets

TEACHING RESOURCES
- Index of Sheets
- Introduction
- Schemes of Work
- Answers
- The Design Process
- The Design Brief
- Investigation / Research
- Developing a Specification
- Design
- Design Review (group task)
- Soldering in Ten Steps
- Resistor Values
- LEDs & Current Limit Resistors
- LEDs Continued
- Evaluation
- Packaging Design

ESSENTIAL INFORMATION
- Build Instructions
- Checking Your Battery Tester PCB
- Testing the PCB
- Adding an On / Off Switch
- Fault Finding
- Designing the Enclosure
- How the Battery Tester Works
- Instruction Manual
- Online Information

Introduction

About the project kit

Both the project kit and the supporting material have been carefully designed for use in KS3 Design and Technology lessons. The project kit has been designed so that even teachers with a limited knowledge of electronics should have no trouble using it as a basis from which they can form a scheme of work.

The project kits can be used in two ways:

1. As part of a larger project involving all aspects of a product design, such as designing an enclosure for the electronics to fit into.
2. On their own as a way of introducing electronics and electronic construction to students over a number of lessons.

This booklet contains a wealth of material to aid the teacher in either case.

Using the booklet

The first few pages of this booklet contains information to aid the teacher in planning their lessons and also covers worksheet answers. The rest of the booklet is designed to be printed out as classroom handouts. In most cases all of the sheets will not be needed, hence there being no page numbers, teachers can pick and choose as they see fit.

Please feel free to print any pages of this booklet to use as student handouts in conjunction with Kitronik project kits.

Support and resources

You can also find additional resources at www.kitronik.co.uk. There are component fact sheets, information on calculating resistor and capacitor values, puzzles and much more.

Kitronik provide a next day response technical assistance service via e-mail. If you have any questions regarding this kit or even suggestions for improvements, please e-mail us at:

support@kitronik.co.uk

Alternatively, phone us on 0845 8380781.

Schemes of Work

Two schemes of work are included in this pack; the first is a complete project including the design & manufacture of an enclosure for the kit (below). The second is a much shorter focused practical task covering just the assembly of the kit (next page). Equally, feel free to use the material as you see fit to develop your own schemes.

Before starting we would advise that you to build a kit yourself. This will allow you to become familiar with the project and will provide a unit to demonstrate.

Complete product design project including electronics and enclosure

Hour 1	Introduce the task using 'The Design Brief' sheet. Demonstrate a built unit. Take students through the design process using 'The Design Process' sheet. Homework: Collect examples of electronic products that are used for charging and testing batteries. List the common features of these products on the 'Investigation / Research' sheet.
Hour 2	Develop a specification for the project using the 'Developing a Specification' sheet. Resource: Sample of products designed for the target age group of this project. Homework: Using the internet or other search method, find out what is meant by 'design for manufacture'. List five reasons why design for manufacture should be considered on any design project.
Hour 3	Read 'Designing the Enclosure' sheet. Develop a product design using the 'Design' sheet. Homework: Complete design.
Hour 4	Split the students into groups and get them to perform a group design review using the 'Design Review' sheet.
Hour 5	Using the 'Soldering in Ten Steps' sheet, demonstrate and get students to practice soldering. Start the 'Resistor Value' worksheet. Homework: Complete any of the remaining resistor tasks.
Hour 6	Build the electronic kit using the 'Build Instructions'.
Hour 7	Complete the build of the electronic kit. Check the completed PCB and fault find if required using the 'Checking Your Battery Tester PCB' section and the fault finding flow chart. Homework: Read 'How the Battery Tester Works' sheet.
Hour 8	Using cardboard, get the students to model their enclosure design. Allow them to make alterations to their design if the model shows any areas that need changing.
Hour 9	Build the enclosure. Homework: Collect some examples of instruction manuals.
Hour 10	Build the enclosure. Homework: Read 'Instruction Manual' sheet and start developing instructions for the battery tester design.
Hour 11	Build the enclosure. Homework: Complete instructions for the battery tester design.
Hour 12	Using the 'Evaluation' and 'Improvement' sheet, get the students to evaluate their final product and state where improvements can be made.

Additional Work

Package design for those who complete ahead of others.

Electronics only

Hour 1	Introduction to the kit demonstrating a built unit. Using the 'Soldering in Ten Steps' sheet, practice soldering.
Hour 2	Build the kit using the 'Build Instructions'.
Hour 3	Check the completed PCB and fault find if required using 'Checking Your Battery Tester PCB' and fault finding flow chart.

Answers

Resistor questions

1st Band	2nd Band	Multiplier x	Value
Brown	**Black**	**Yellow**	***100,000 Ω***
Green	**Blue**	**Brown**	***560 Ω***
Brown	**Grey**	**Yellow**	***180,000Ω***
Orange	**White**	**Black**	***39Ω***

Value	1st Band	2nd Band	Multiplier x
180 Ω	**Brown**	**Grey**	***Brown***
3,900 Ω	**Orange**	**White**	***Red***
47,000 (47K) Ω	**Yellow**	**Violet**	***Orange***
1,000,000 (1M) Ω	**Brown**	**Black**	***Green***

The Design Process

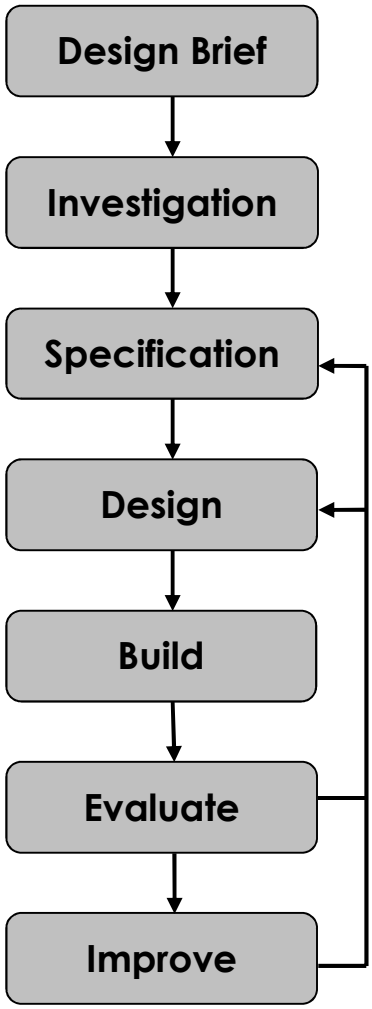

The design process can be short or long, but will always consist of a number of steps that are the same on every project. By splitting a project into these clearly defined steps, it becomes more structured and manageable. The steps allow clear focus on a specific task before moving to the next phase of the project. A typical design process is shown on the right.

Design brief

What is the purpose or aim of the project? Why is it required and who is it for?

Investigation

Research the background of the project. What might the requirements be? Are there competitors and what are they doing? The more information found out about the problem at this stage, the better, as it may make a big difference later in the project.

Specification

This is a complete list of all the requirements that the project must fulfil - no matter how small. This will allow you to focus on specifics at the design stage and to evaluate your design. Missing a key point from a specification can result in a product that does not fulfil its required task.

Design

Develop your ideas and produce a design that meets the requirements listed in the specification. At this stage it is often normal to prototype some of your ideas to see which work and which do not.

Build

Build your design based upon the design that you have developed.

Evaluate

Does the product meet all points listed in the specification? If not, return to the design stage and make the required changes. Does it then meet all of the requirements of the design brief? If not, return to the specification stage and make improvements to the specification that will allow the product to meet these requirements and repeat from this point. It is normal to have such iterations in design projects, though you normally aim to keep these to a minimum.

Improve

Do you feel the product could be improved in any way? These improvements can be added to the design.

The Design Brief

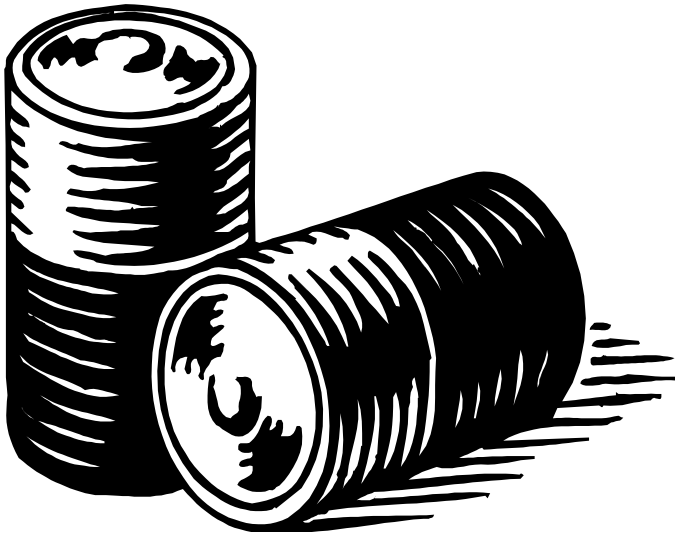

A battery manufacturer has an idea for a simple and cheap electronic battery tester for checking how much charge is left in AA batteries. They believe that this product could be successful, provided that it is developed correctly for the mass market.

The battery tester has been developed to a working prototype Printed Circuit Board (PCB) stage.

The manufacturer is unsure how the final product should look and feel. The manufacturer has asked you to develop the product for its target market, meeting all of the requirements for a product of this type.

Description of the battery tester

The battery tester has four LEDs to indicate the level of charge that is left in the battery under test. There is a single cell battery holder into which the battery to be tested should be placed, and another triple battery holder for the batteries that power the circuit.

Complete Circuit

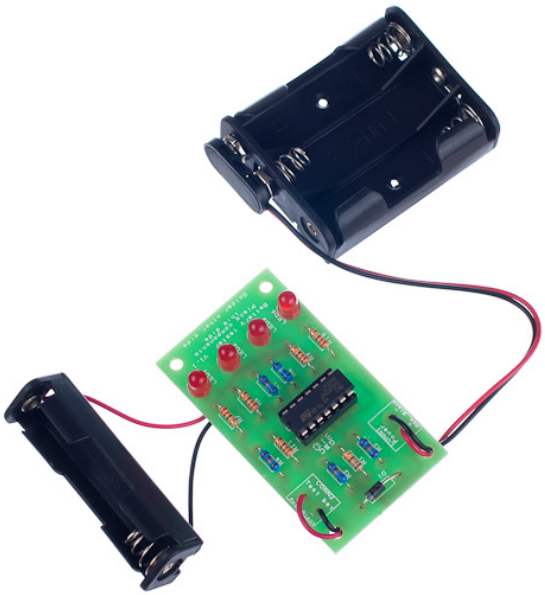

A fully built circuit is shown below.

Investigation / Research

Using a number of different search methods, find examples of similar products that are already on the market. Use additional pages if required.

Name…… Class……

Developing a Specification

Using your research into the target market for the product, identify the key requirements for the product and explain why each of these is important.

Name…… Class……

Requirement	Reason
Example: The holder for the battery under test must be easy to access.	Example: To make it easy to test different batteries.

Design

Develop your ideas to produce a design that meets the requirements listed in the specification.

Name…… Class……

Design Review (group task)

Split into groups of three or four. Take it in turns to review each person's design against the requirements of their specification. Also look to see if you can spot any additional aspects of each design that may cause problems with the final product. This will allow you to ensure that you have a good design and catch any faults early in the design process. Note each point that is made and the reason behind it. Decide if you are going to accept or reject the comment made. Use these points to make improvements to your initial design.

Comment	Reason for comment	Accept or Reject

Soldering in Ten Steps

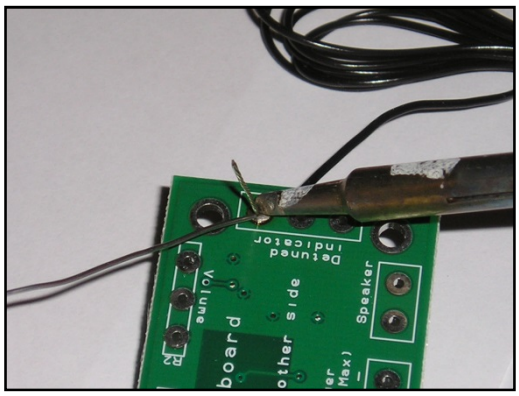

1. Start with the smallest components working up to the taller components, soldering any interconnecting wires last.
2. Place the component into the board, making sure that it goes in the right way around and the part sits flush against the board.
3. Bend the leads slightly to secure the part.
4. Make sure that the soldering iron has warmed up and if necessary, use the damp sponge to clean the tip.
5. Place the soldering iron on the pad.
6.

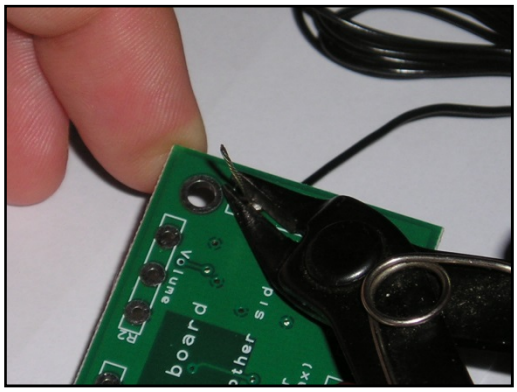

Using your free hand, feed the end of the solder onto the pad (top picture).
7. Remove the solder, then the soldering iron.
8. Leave the joint to cool for a few seconds.
9.

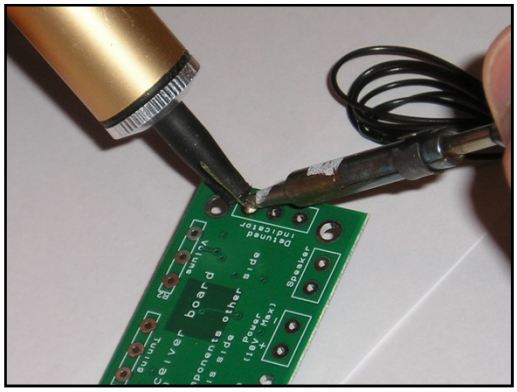

Using a pair of cutters, trim the excess component lead (middle picture).
10. If you make a mistake heat up the joint with the soldering iron, whilst the solder is molten, place the tip of your solder extractor by the solder and push the button (bottom picture).

Solder joints

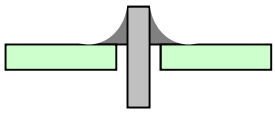 Good solder joint	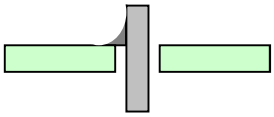 Too little solder	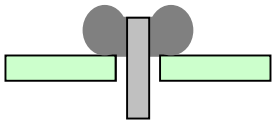 Too much solder

Resistor Values

A resistor is a device that opposes the flow of electrical current. The bigger the value of a resistor, the more it opposes the current flow. The value of a resistor is given in Ω (ohms) and is often referred to as its 'resistance'.

Identifying resistor values

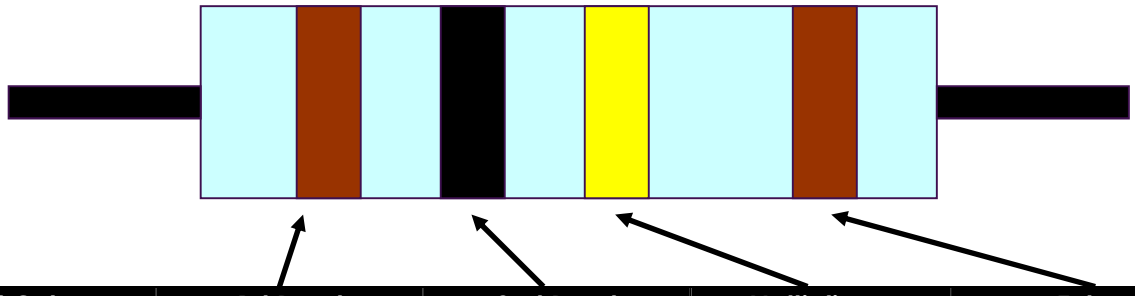

Band Colour	1st Band	2nd Band	Multiplier x	Tolerance
Silver			÷ 100	10%
Gold			÷ 10	5%
Black	0	0	1	
Brown	1	1	10	1%
Red	2	2	100	2%
Orange	3	3	1000	
Yellow	4	4	10,000	
Green	5	5	100,000	
Blue	6	6	1,000,000	
Violet	7	7		
Grey	8	8		
White	9	9		

Example: Band 1 = Red, Band 2 = Violet, Band 3 = Orange, Band 4 = Gold

The value of this resistor would be:
2 (Red) **7** (Violet) x **1,000** (Orange) = 27 x 1,000
= **27,000** with a 5% tolerance (gold)
= **27KΩ**

Too many zeros?

Kilo ohms and mega ohms can be used:

1,000Ω = 1K

1,000K = 1M

Resistor identification task

Calculate the resistor values given by the bands shown below. The tolerance band has been ignored.

1st Band	2nd Band	Multiplier x	Value
Brown	Black	Yellow	
Green	Blue	Brown	
Brown	Grey	Yellow	
Orange	White	Black	

Calculating resistor markings

Calculate what the colour bands would be for the following resistor values.

Value	1st Band	2nd Band	Multiplier x
180 Ω			
3,900 Ω			
47,000 (47K) Ω			
1,000,000 (1M) Ω			

What does tolerance mean?

Resistors always have a tolerance but what does this mean? It refers to the accuracy to which it has been manufactured. For example if you were to measure the resistance of a gold tolerance resistor you can guarantee that the value measured will be within 5% of its stated value. Tolerances are important if the accuracy of a resistors value is critical to a design's performance.

Preferred values

There are a number of different ranges of values for resistors. Two of the most popular are the E12 and E24. They take into account the manufacturing tolerance and are chosen such that there is a minimum overlap between the upper possible value of the first value in the series and the lowest possible value of the next. Hence there are fewer values in the 10% tolerance range.

E-12 resistance tolerance (± 10%)											
10	12	15	18	22	27	33	39	47	56	68	82

E-24 resistance tolerance (± 5 %)											
10	11	12	13	15	16	18	20	22	24	27	30
33	36	39	43	47	51	56	62	68	75	82	91

LEDs & Current Limit Resistors

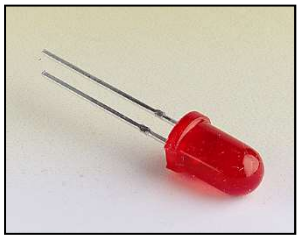

Before we look at LEDs, we first need to start with diodes. Diodes are used to control the direction of flow of electricity. In one direction they allow the current to flow through the diode, in the other direction the current is blocked.

An LED is a special diode. LED stands for Light Emitting Diode. LEDs are like normal diodes, in that they only allow current to flow in one direction, however when the current is flowing the LED lights.

The symbol for an LED is the same as the diode but with the addition of two arrows to show that there is light coming from the diode. As the LED only allows current to flow in one direction, it's important that we can work out which way the electricity will flow. This is indicated by a flat edge on the LED.

For an LED to light properly, the amount of current that flows through it needs to be controlled. To do this we use a current limit resistor. If we didn't use a current limit resistor the LED would be very bright for a short amount of time, before being permanently destroyed.

To work out the best resistor value we need to use Ohms Law. This connects the voltage across a device and the current flowing through it to its resistance.

Ohms Law tells us that the flow of current (I) in a circuit is given by the voltage (V) across the circuit divided by the resistance (R) of the circuit.

$$I = \frac{V}{R}$$

Like diodes, LEDs drop some voltage across them: typically 1.8 volts for a standard LED. However the high brightness LED used in the 'white light' version of the lamp drops 3.5 volts.

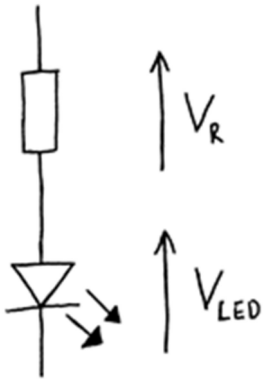

The USB lamp runs off the 5V supply provided by the USB connection so there must be a total of 5 volts dropped across the LED (V_{LED}) and the resistor (V_R). As the LED manufacturer's datasheet tells us that there is 3.5 volts dropped across the LED, there must be 1.5 volts dropped across the resistor. ($V_{LED} + V_R = 3.5 + 1.5 = 5V$).

LEDs normally need about 10mA to operate at a good brightness. Since we know that the voltage across the current limit resistor is 1.5 volts and we know that the current flowing through it is 0.01 Amps, the resistor can be calculated.

Using Ohms Law in a slightly rearranged format:

$$R = \frac{V}{I} = \frac{1.5}{0.01} = 150\Omega$$

Hence we need a 150Ω current limit resistor.

LEDs Continued

The Colour Changing LEDs used in the 'colour' version of the lamp has the current limit resistor built into the LED itself. Therefore no current limit resistor is required. Because of this, a 'zero Ω' resistor is used to connect the voltage supply of 5V directly to the Colour Changing LED.

Packages

LEDs are available in many shapes and sizes. The 5mm round LED is the most common. The colour of the plastic lens is often the same as the actual colour of light emitted – but not always with high brightness LEDs.

Advantages of using LEDs over bulbs

Some of the advantages of using an LED over a traditional bulb are:

Power efficiency	LEDs use less power to produce the same amount of light, which means that they are more efficient. This makes them ideal for battery power applications.
Long life	LEDs have a very long life when compared to normal light bulbs. They also fail by gradually dimming over time instead of a sharp burn out.
Low temperature	Due to the higher efficiency of LEDs, they can run much cooler than a bulb.
Hard to break	LEDs are much more resistant to mechanical shock, making them more difficult to break than a bulb.
Small	LEDs can be made very small. This allows them to be used in many applications, which would not be possible with a bulb.
Fast turn on	LEDs can light up faster than normal light bulbs, making them ideal for use in car break lights.

Disadvantages of using LEDs

Some of the disadvantages of using an LED over a traditional bulb are:

Cost	LEDs currently cost more for the same light output than traditional bulbs. However, this needs to be balanced against the lower running cost of LEDs due to their greater efficiency.
Drive circuit	To work in the desired manner, an LED must be supplied with the correct current. This could take the form of a series resistor or a regulated power supply.
Directional	LEDs normally produce a light that is focused in one direction, which is not ideal for some applications.

Typical LED applications

Some applications that use LEDs are:

- Bicycle lights
- Car lights (break and headlights)
- Traffic lights
- Indicator lights on consumer electronics
- Torches
- Backlights on flat screen TVs and displays
- Road signs
- Information displays
- Household lights
- Clocks

Evaluation

It is always important to evaluate your design once it is complete. This will ensure that it has met all of the requirements defined in the specification. In turn, this should ensure that the design fulfils the design brief.

Check that your design meets all of the points listed in your specification.

Show your product to another person (in real life this person should be the kind of person at which the product is aimed). Get them to identify aspects of the design, which parts they like and aspects that they feel could be improved.

Good aspects of the design	Areas that could be improved

Improvements

Every product on the market is constantly subject to redesign and improvement. What aspects of your design do you feel you could improve? List the aspects that could be improved and where possible, draw a sketch showing the changes that you would make.

Packaging Design

If your product was to be sold in a high street electrical retailer, what requirements would the packaging have? List these giving the reason for the requirement.

Requirement	Reason

Develop a packaging design for your product that meets these requirements. Use additional pages if required.

Kitronik

ESSENTIAL INFORMATION

BUILD INSTRUCTIONS
CHECKING YOUR PCB & FAULT-FINDING
MECHANICAL DETAILS
HOW THE KIT WORKS

MEASURE THE REMAINING CAPACITY OF AA BATTERIES WITH THIS

BATTERY TESTER KIT

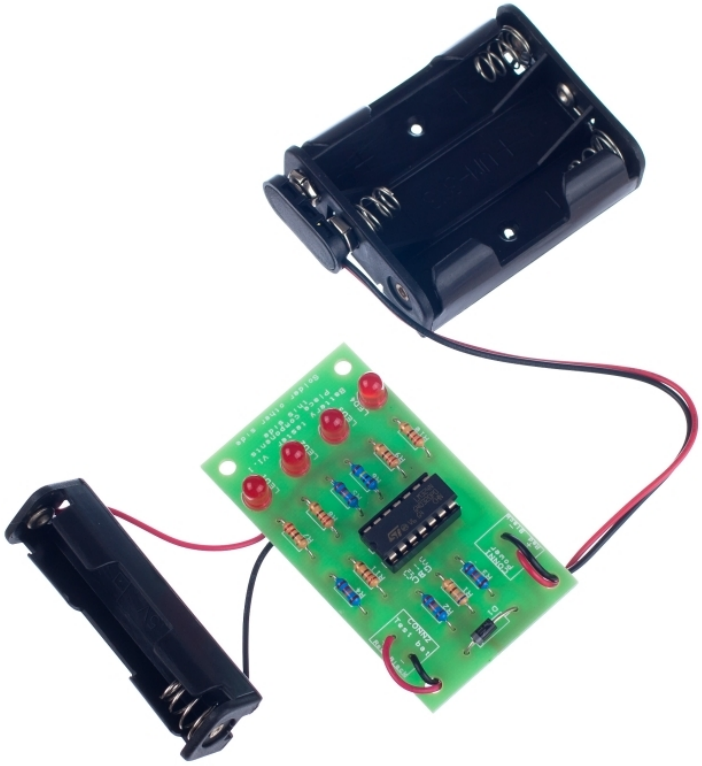

Version 2.0

Battery Tester Essentials

www.kitronik.co.uk/2102

Build Instructions

Before you start, take a look at the Printed Circuit Board (PCB). The components go in the side with the writing on and the solder goes on the side with the tracks and silver pads.

1 PLACE RESISTORS

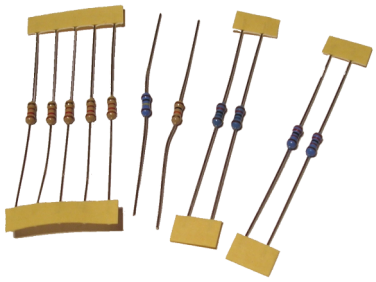

Start with the eleven resistors:
The text on the PCB shows where R1, R2 etc go.
Ensure that you put the resistors in the right place.

PCB Ref	Value	Colour Bands
R1	680Ω	Blue, grey, brown
R2, R3, R4 & R5	22KΩ	Red, red, orange
R6	100KΩ	Brown, black, yellow
R7, R8, R9, R10 & R11	220Ω	Red, red, brown

5 band resistors

Some high tolerance resistors use 5 bands, not 4. These instructions relate to four band resistors. If your kit has 5 band resistors, it will have a black band in the centre and the multiplier band will be one colour lower.
i.e. 22K (tolerance not shown)
4 band = Red, red, orange
5 band = Red, red, black, red

2 SOLDER THE DIODE

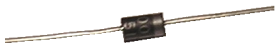

Place the diode into the PCB where it is labelled D1. The diode has to go in the correct way around. You will see that there is a silver line around one end. This matches the corresponding line on the PCB. Solder into place once you are happy that it's correct.

3 SOLDER THE IC HOLDER

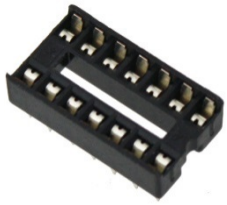

Solder the Integrated Circuit (IC) holder into IC1. When putting this into the board, be sure to get it the right way around. The notch on the IC holder should line up with the notch on the lines marked on the PCB.

4 SOLDER THE LEDs

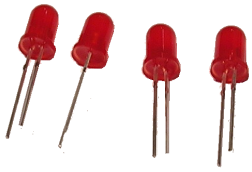

Solder the four Light Emitting Diodes (LEDs) into LED1 – LED4. It does not matter which goes where, but the battery tester won't work if they don't go in the right way around. If you look carefully one side of the LED has a flat edge, which must line up with the flat edge on the lines on the PCB.

5 ATTATCH THE BATTERY CLIP

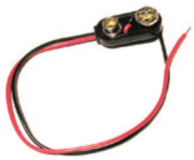

The battery connector should be soldered into the ‘CONN1 Power’ terminal. The red wire must go to the ‘+’ terminal and the black wire must go to the ‘–’ terminal.

6 ATTACH THE TEST BATTERY HOLDER

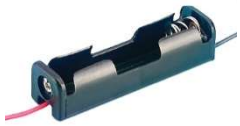

The single test battery holder should be soldered into the ‘CONN2 Test bat’ terminal. The red wire must go to the ‘+’ terminal and the black wire must go to the ‘–’ terminal.

7 INSERT THE IC INTO THE HOLDER

The IC can be put into the holder, ensuring that the notch on the chip lines up with the notch on the holder.

Checking Your Battery Tester PCB

Check the following before you insert the batteries:

Check the bottom of the board to ensure that:

- All holes (except the 4 large 3mm holes) are filled with the lead of a component.
- All these leads are soldered.
- Pins next to each other are not soldered together.

Check the top of the board to ensure that:

- The notch on the IC and the IC holder are in the same orientation as the markings on the printed circuit board.
- All of the resistors are in the correct places.
- The four LEDs are in the right way around.
- The red wire on the battery connector goes to the '+' terminal on the power terminals and the black wire goes to the '-' terminal.
- The red wire on the test battery holder goes to the '+' terminal on the test battery terminals and the black wire goes to the '-' terminal.

Testing the PCB

Make sure that the battery tester is powered up. Using a power supply or the battery tester, clip the black lead onto the spring section of the test battery holder and the red lead to the other end. Start at zero Volts and vary the voltage upward to 1.5 Volts. Do not exceed 1.5 Volts. Check that the LEDs light at approximately the voltages listed in the table below. If this is not the case, use the fault finding flow chart to fix the problem.

Voltage	Number of LEDs that light
0 – 0.9	1
0.9 – 1.1	2
1.1 – 1.3	3
1.3 – 1.5	4

Adding an On / Off Switch

If you wish to add a power switch, don't solder both ends of the battery clip directly into the board, instead:

1

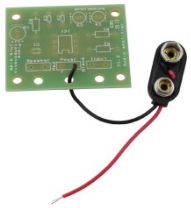

Solder one end of the battery clip to the PCB, either black to '-' or red to '+'.

2

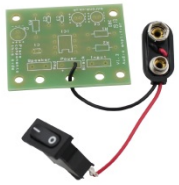

Solder the other end of the battery clip to the on / off switch.

3

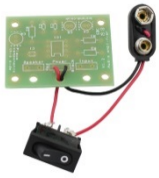

Using a piece of wire, solder the remaining terminal on the on / off switch to the remaining power connection on the PCB.

Fault finding flow chart - page 1

Start
Power the board up

Is LED1 on?

No

Check
- The batteries are good and in the right way around
- The power clip is in the right place and connected the right way around and soldered
- R7 is the right value and for dry joints
- LED1 is in the right way around, for dry joints and shorts
- IC1 pins 3 & 4 for a short

Yes

Set the test battery voltage to 0.7V (either on the power supply, or turn the tester dial fully anti clockwise)

Are LEDs 2 - 4 all off?

Yes

No

LED2 is always on - Check
- IC1 for a dry joint or short on pin 10
- R5 & R6 are in the right place

LED3 is always on - Check
- IC1 for a dry joint on pin 12

LED4 is always on - Check
- IC1 for a dry joint on pin 5
- R5 for a dry joint

LED2 & LED 3 is always on - Check
- IC1 for a short on pins 5 & 6 and 12 & 13
- R2 & R4 for a dry joint
- R1 - R3 & R6 are the right value

All LEDs on - Check
- IC1 for a dry joint on pin 1 & 2
- R1, R2 & R11 for dry joints
- R1, R3 & R11 are the right value

Set the test battery voltage to 1.5V (either on the power supply, or turn the tester dial fully clockwise)

Go to page 2

Fault finding flow chart - page 2

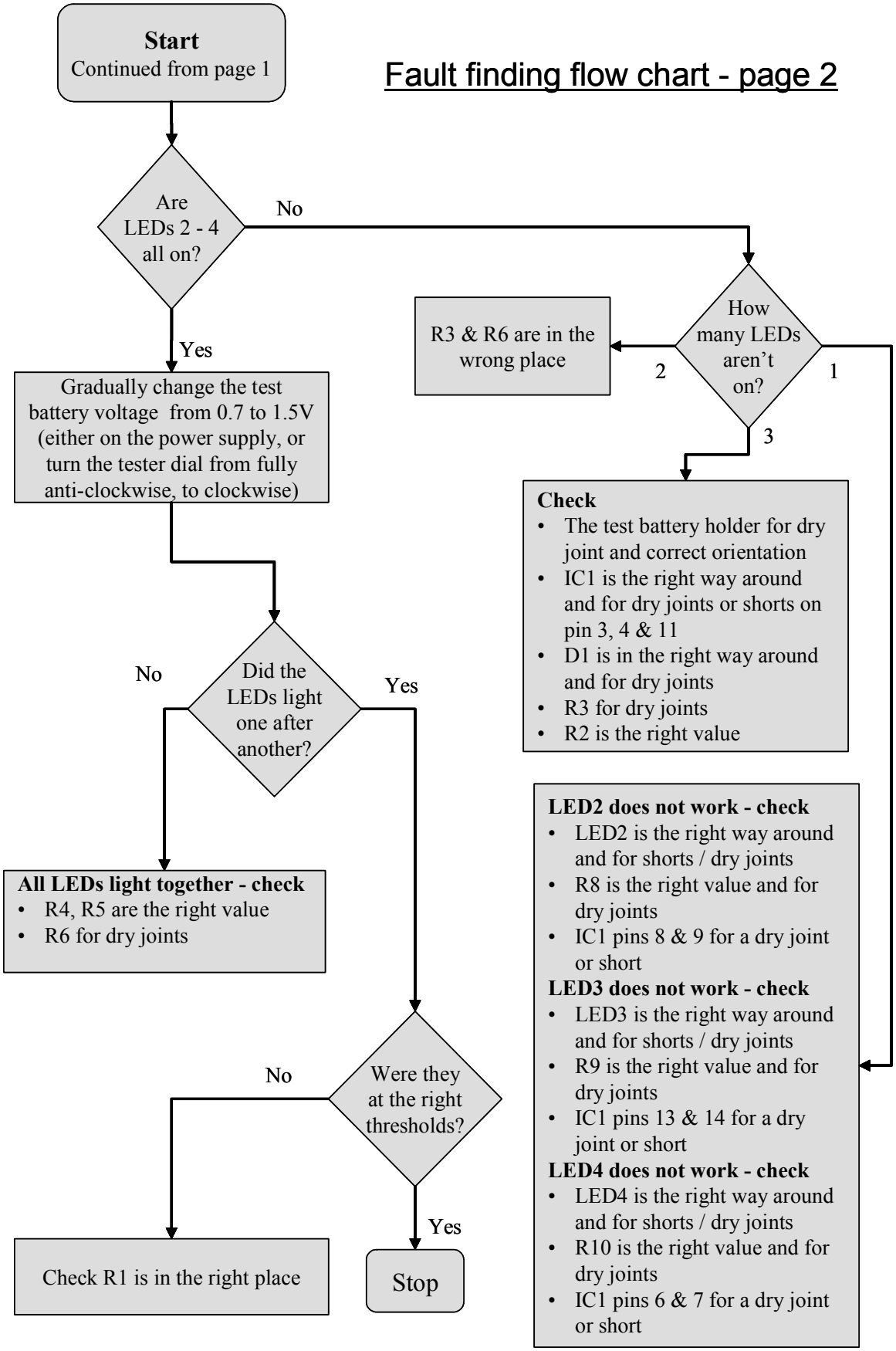

Designing the Enclosure

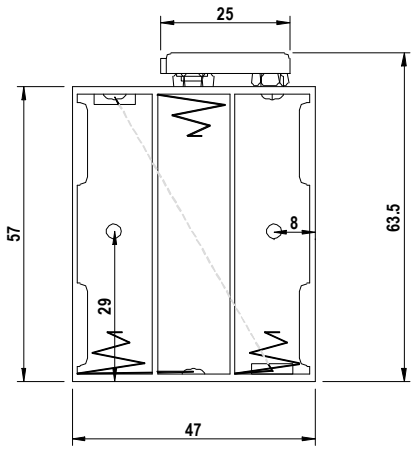

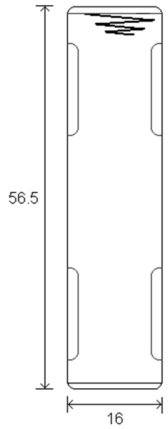

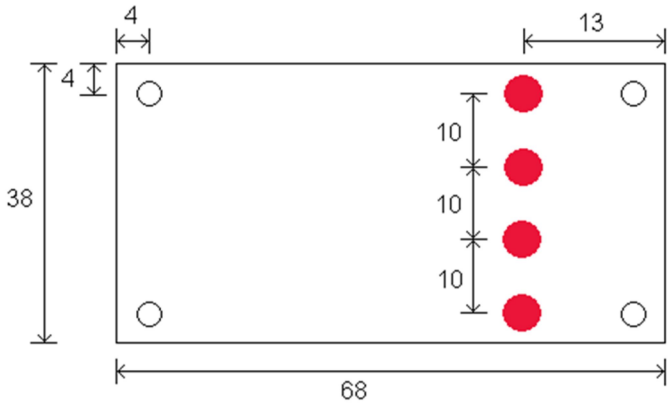

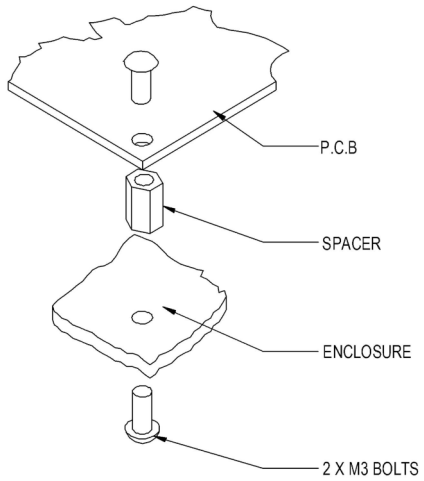

When you design the enclosure, you will need to consider:

- The size of the PCB (below right, four mounting holes are 3.3mm).
- Where the LEDs are situated (diameter 5mm).
- Access to the batteries to allow them to be changed (below left).
- Where the battery holder for the test battery will be located (below centre).

Technical drawings of these items are illustrated on this page, which should help you to design your enclosure. All dimensions are in mm. The depth of both battery holders is 14mm.

Mounting the PCB to the enclosure

The drawing to the left shows how a hex spacer can be used with two bolts to fix the PCB to the enclosure.

Your PCB has four mounting holes designed to take M3 bolts.

How the Battery Tester Works

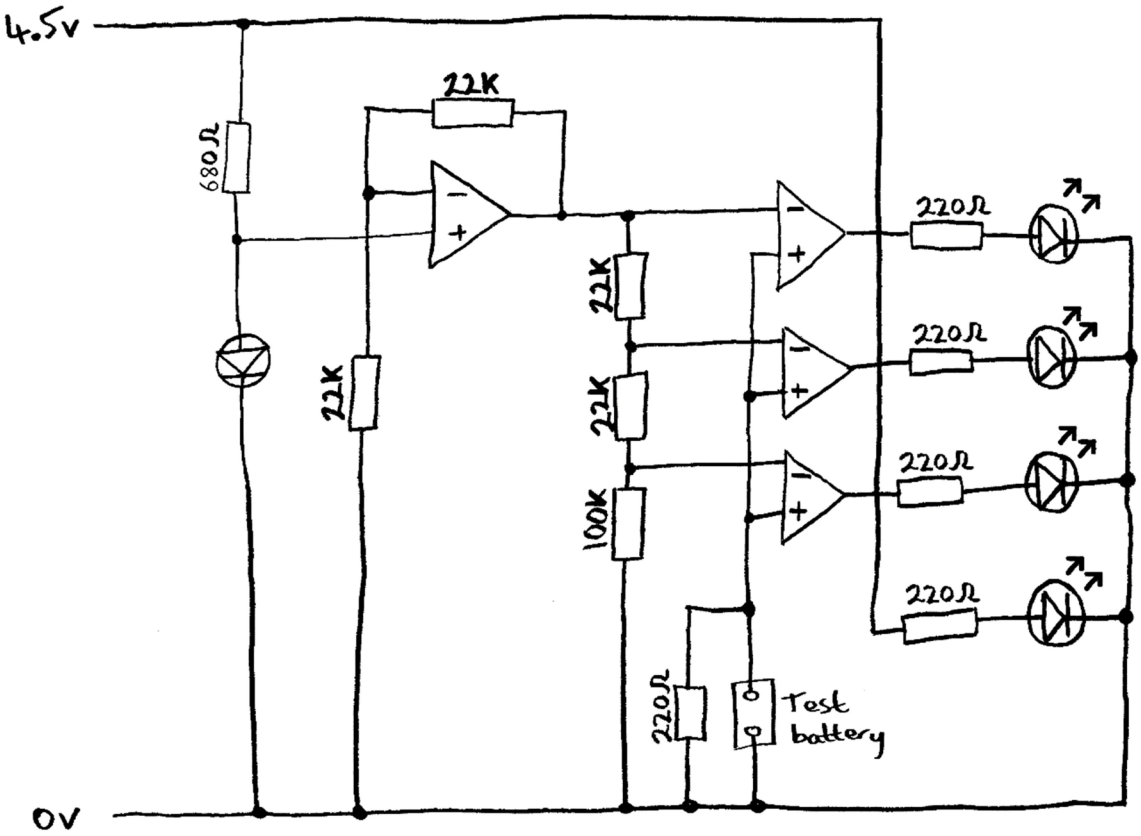

Comparators are used to compare one signal to another. They have two inputs: one labelled with a '-' and the other with a '+'. If the voltage on the '+' input is greater than that on the '-', then the output (the point of the triangle) will be 4.5V. If the signal on the '-' input is larger than the '+' input, then the output becomes zero.

Each of the three operational amplifiers (op amps) on the right of the diagram are operating as comparators as described above. The '+' input to each comes directly from the battery under test. The '-' inputs are held at pre-determined levels that equate to the different stages of decay in battery voltage. As the battery gets flatter, the voltage falls. As this becomes lower than the pre-determined levels, the corresponding LED goes out.

To produce the pre-determined levels, you require a consistent voltage reference. This is produced as follows. The diode and 680Ω resistor on the left of the diagram produce a reference voltage of 0.65V (which is the drop over the diode). This is fed into the '+' input on the op amp (on the left). The gain or amplification of the op amp in this circuit is 2 (given by, 1+ (22K÷22K)). Therefore the output of the op amp will be at 2 x 0.65V = 1.3V.

This 1.3V is the first pre-determined level. The other (lower) levels are produced by applying a potential divider across this 1.3V and 0V.

The 220Ω between the op amp and the LEDs limit the flow of electricity into the LED. This controls the brightness and stops the LED from burning out.

Instruction Manual

Your electronic battery tester is going to be supplied with some user instructions. Using the information below, and anything else that you feel should be included, write a set of instructions that will allow someone else to use your battery tester design. Try to make the instruction clear and easy to follow.

You may wish to collect a number of example instruction manuals. This will allow you to decide what style of instructions you feel are simple to follow.

Using the battery tester

- To turn the battery tester on, connect the battery holder to the battery clip (unless you have added an on/off switch).
- When the battery tester is turned on, LED1 will light up.
- The test battery should be placed in the 'test battery' holder.
- The LEDs will light to indicate the state of the battery as follows.
    - LED 1 only = very flat
    - LED 1 + LED 2 = battery capacity low
    - LED 1 + LED 2 + LED 3 = battery capacity above half
    - All LEDs = battery full
- The circuit will gradually flatten the batteries even when it is not being used to test a battery so the batteries should be left unconnected when not in use.

Online Information

Two sets of information can be downloaded from the product page where the kit can also be reordered from. The 'Essential Information' contains all of the information that you need to get started with the kit and the 'Teaching Resources' contains more information on soldering, components used in the kit, educational schemes of work and so on and also includes the essentials. Download from:

www.kitronik.co.uk/2102

This kit is designed and manufactured in the UK by Kitronik

Telephone: +44 (0) 845 8380781

Sales email: sales@kitronik.co.uk

Tech support email: support@kitronik.co.uk

Web: www.kitronik.co.uk

www.kitronik.co.uk/twitter

www.kitronik.co.uk/facebook

www.kitronik.co.uk/youtube

www.kitronik.co.uk/google

Every effort has been made to ensure that these notes are correct, however Kitronik accept no responsibility for issues arising from errors / omissions in the notes.

© Kitronik Ltd - Any unauthorised copying / duplication of this booklet or part thereof for purposes except for use with Kitronik project kits is not allowed without Kitronik's prior consent.